Domino halving

Use the dominoes to create a number sentence.
The first one has been done for you.

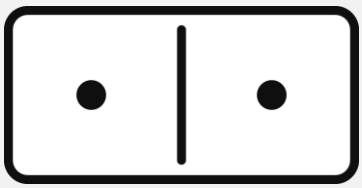	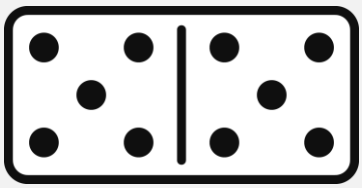	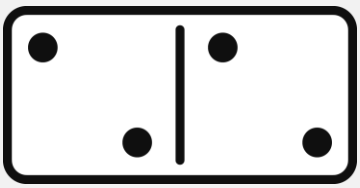
Half of 2 is 1.		
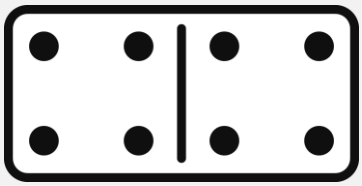	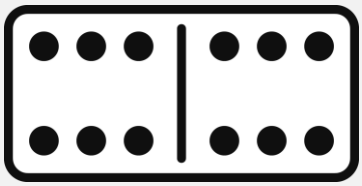	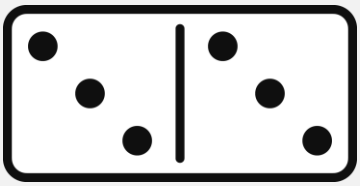
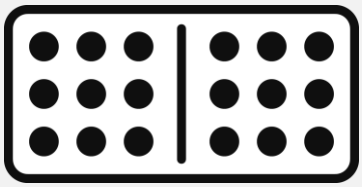	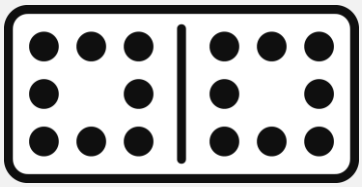	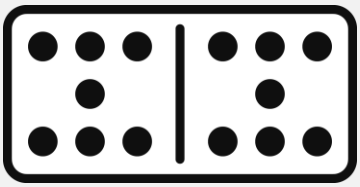

© Primary Stars Education

Domino halving

Represent your own number sentences on the dominoes.
The first one has been done for you.

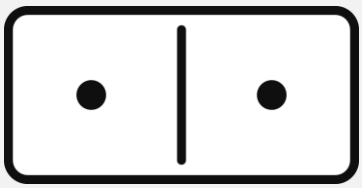	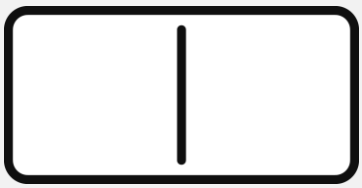	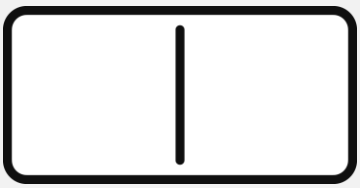
Half of 2 is 1.		
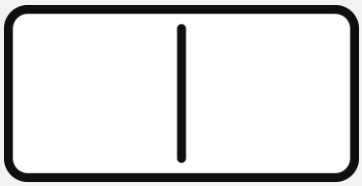	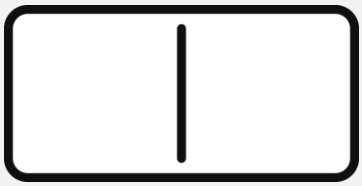	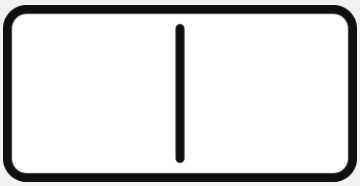
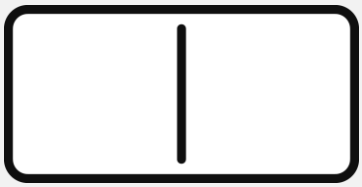	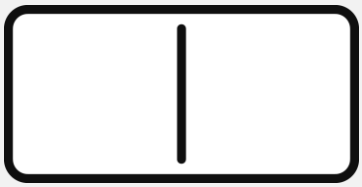	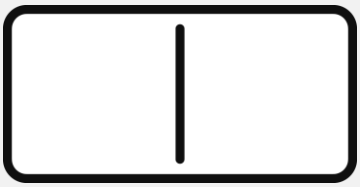

© Primary Stars Education

Answers - Domino halving

Use the dominoes to create a number sentence.
The first one has been done for you.

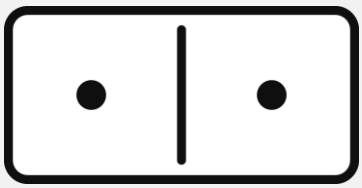	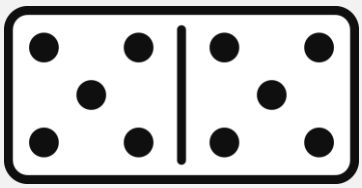	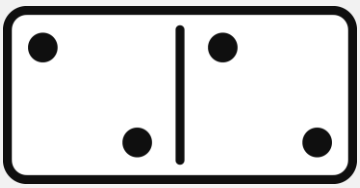
Half of 2 is 1.	Half of 10 is 5.	Half of 4 is 2.
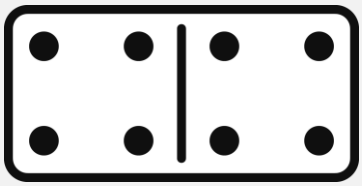	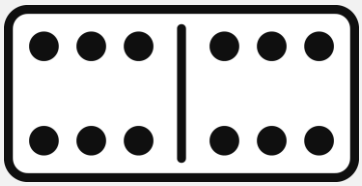	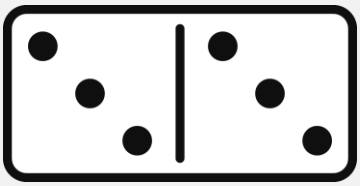
Half of 8 is 4.	Half of 12 is 6.	Half of 6 is 3.
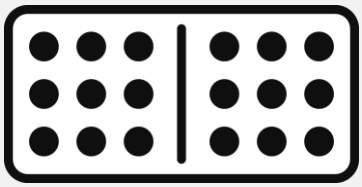	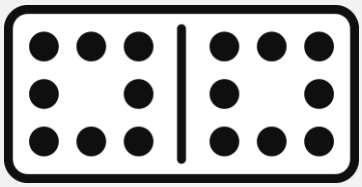	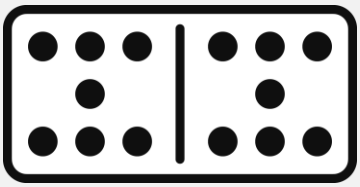
Half of 18 is 9.	Half of 16 is 8.	Half of 14 is 7.

© Primary Stars Education