Adding Equal Groups

Introduction

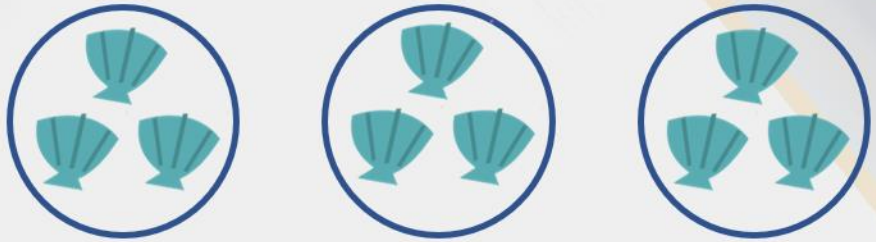

There are _____ groups of _____ shells.

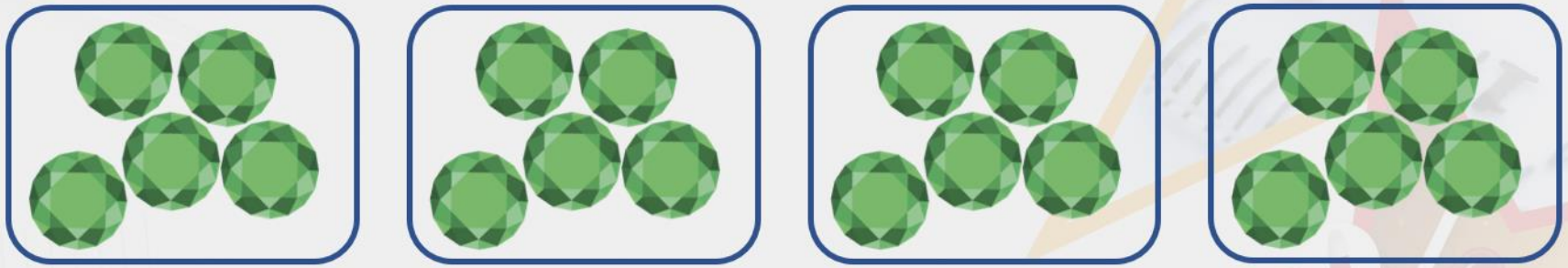

There are _____ groups of _____ jewels.

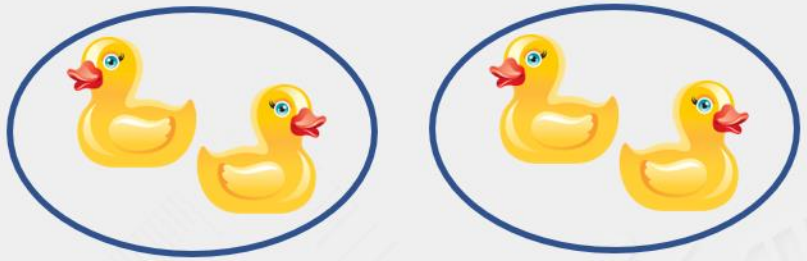

There are _____ groups of _____ ducks.

CLASSROOM Secrets
© Classroom Secrets Limited 2018

Introduction

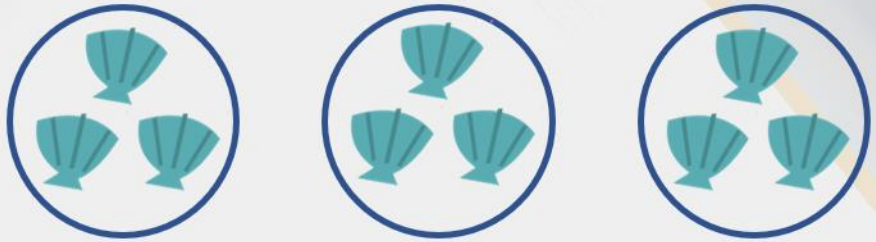

There are ___3___ groups of ___3___ shells.

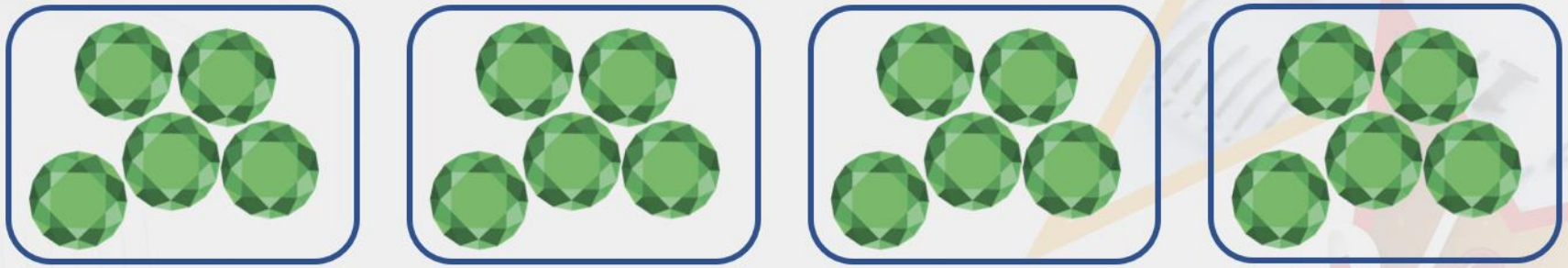

There are ___4___ groups of ___5___ jewels.

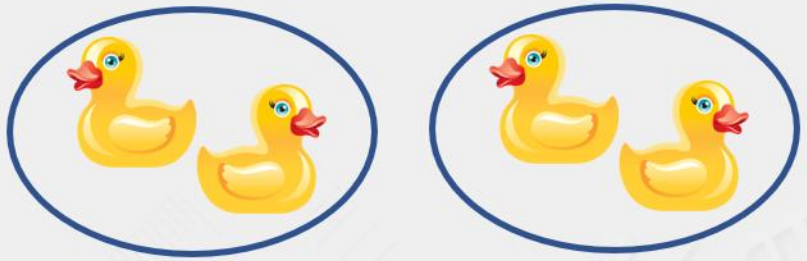

There are ___2___ groups of ___2___ ducks.

CLASSROOM Secrets
© Classroom Secrets Limited 2018

Fluency

Write an addition sum to represent the picture below?

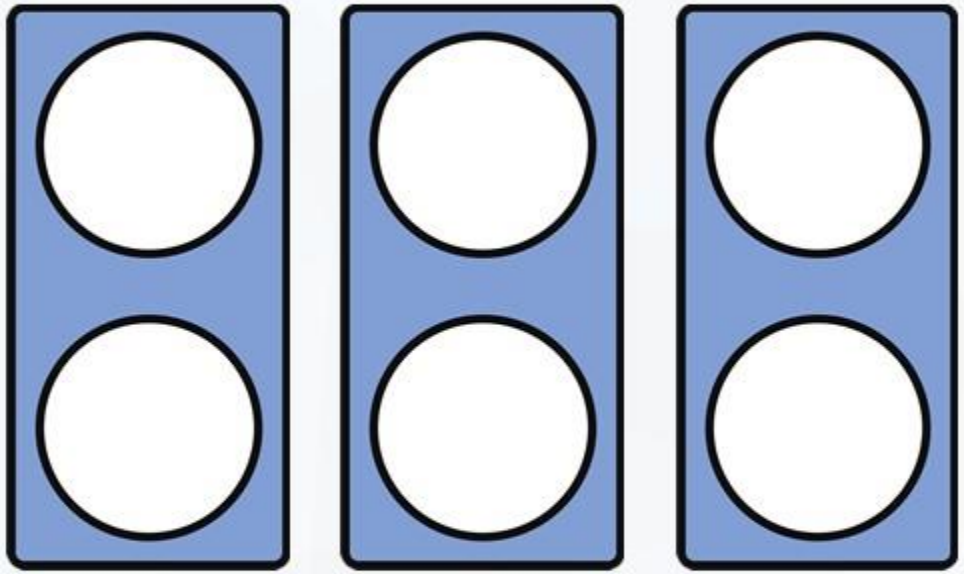

© Primary Stars Education

Fluency

Write an addition sum to represent the picture below?

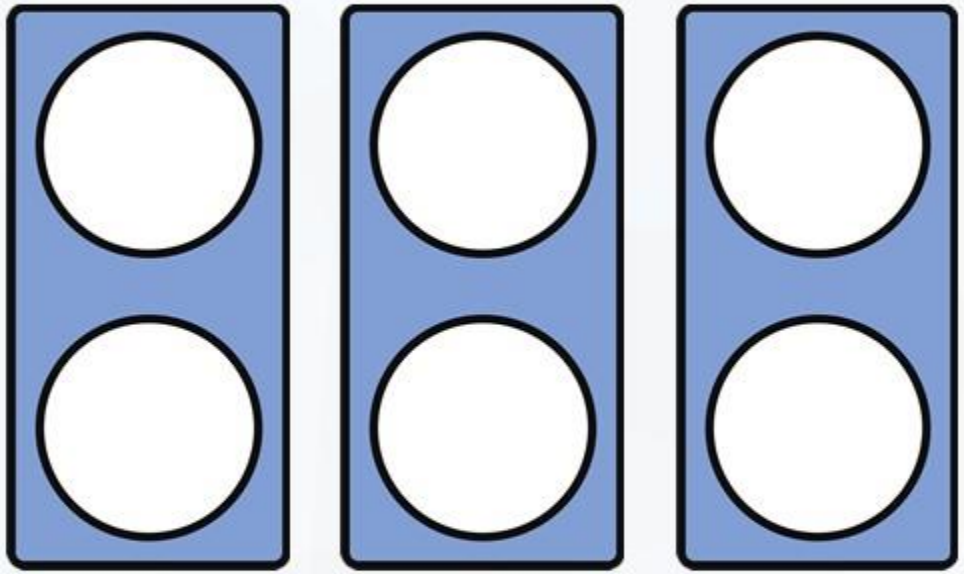

$2 + 2 + 2 = 6$

© Primary Stars Education

Fluency

Write an addition sum to represent the picture below?

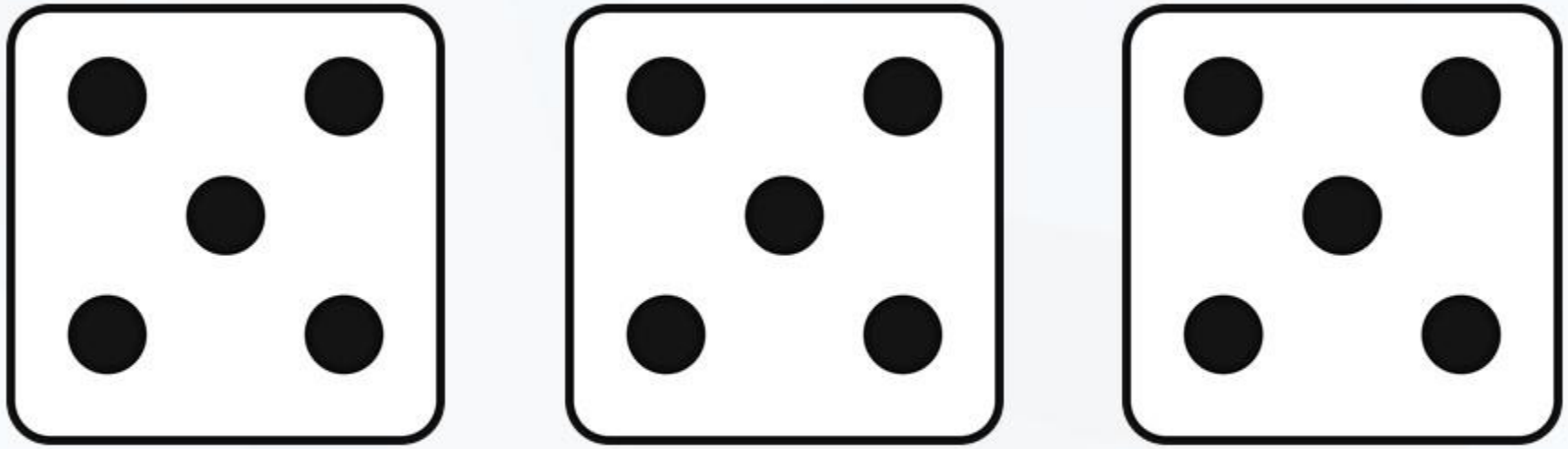

© Primary Stars Education

Fluency

Write an addition sum to represent the picture below?

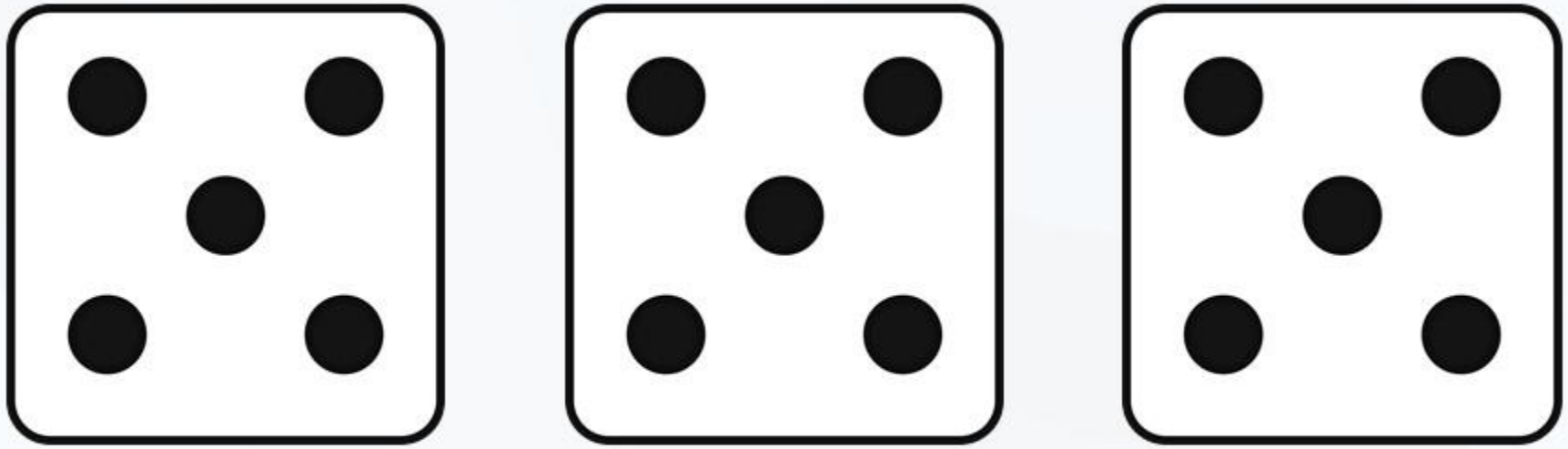

5 + 5 + 5 = 15

© Primary Stars Education

Sue says,

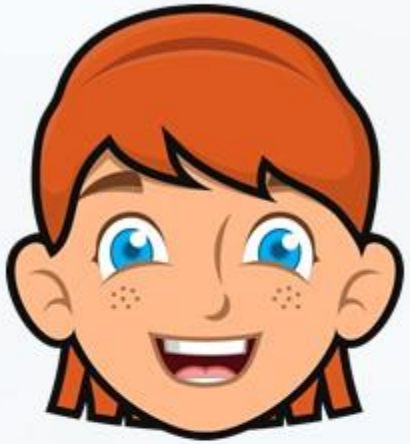

The picture shows 3 + 3.

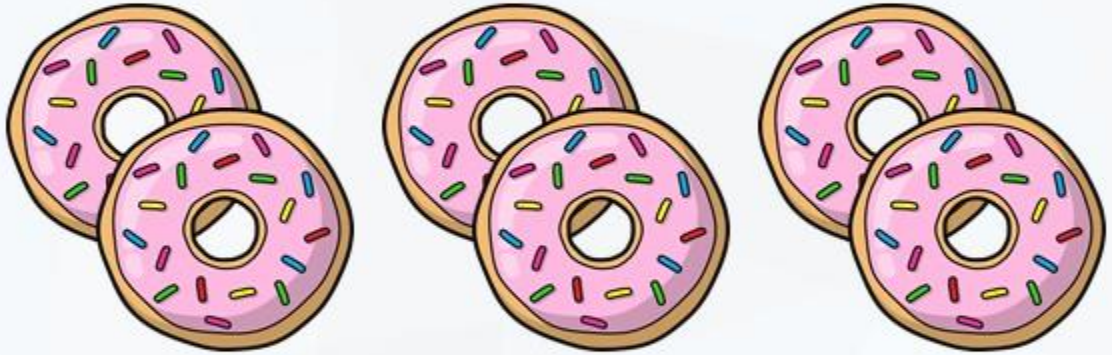

Is Sue correct?

© Primary Stars Education

Sue says,

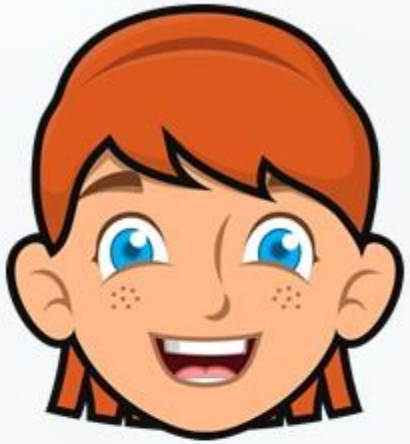

The picture shows 3 + 3.

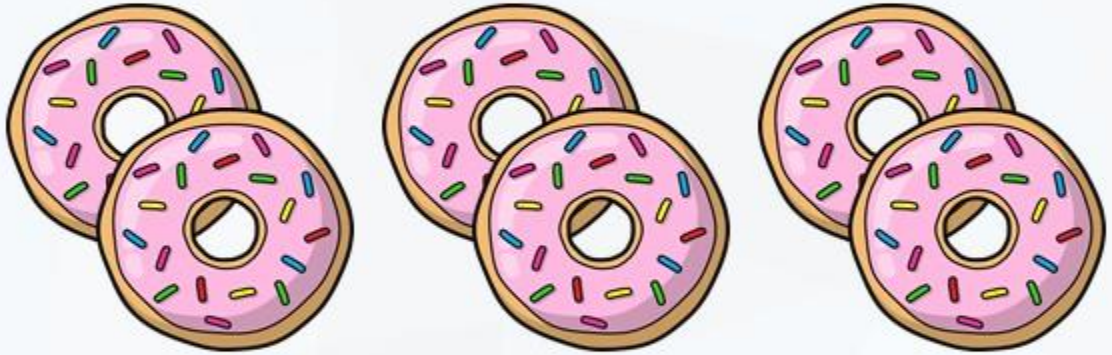

Is Sue correct?

No Sue is not correct, the picture shows 2 + 2 + 2.

© Primary Stars Education

Fluency

Match each picture to the correct addition sum.

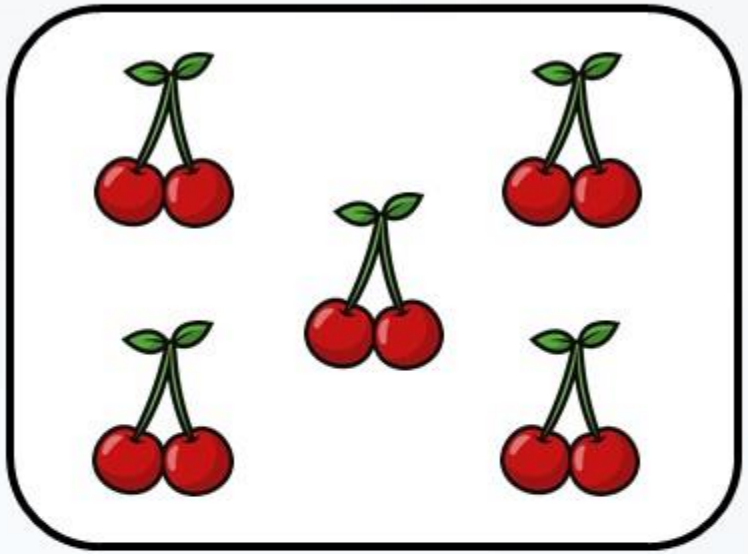

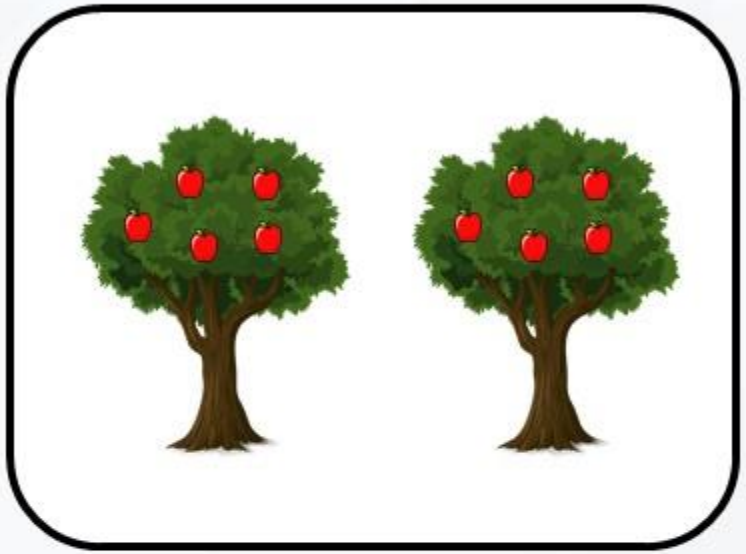

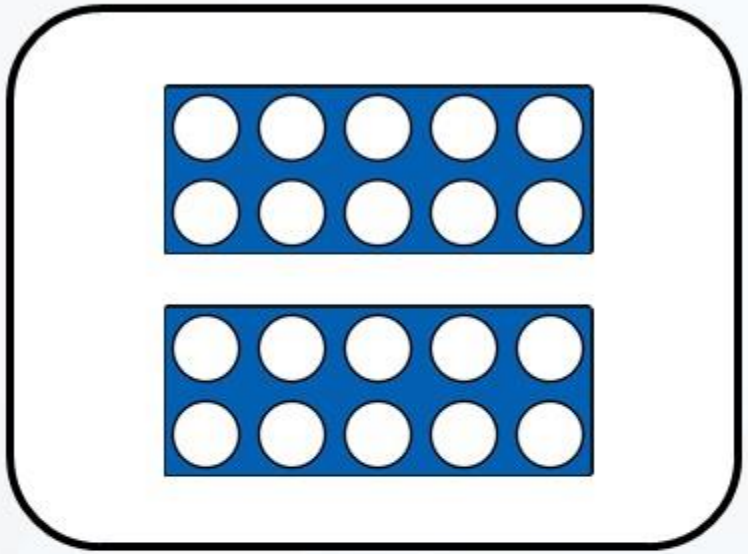

10 + 10

5 + 5

2 + 2 + 2 +2 + 2

© Primary Stars Education

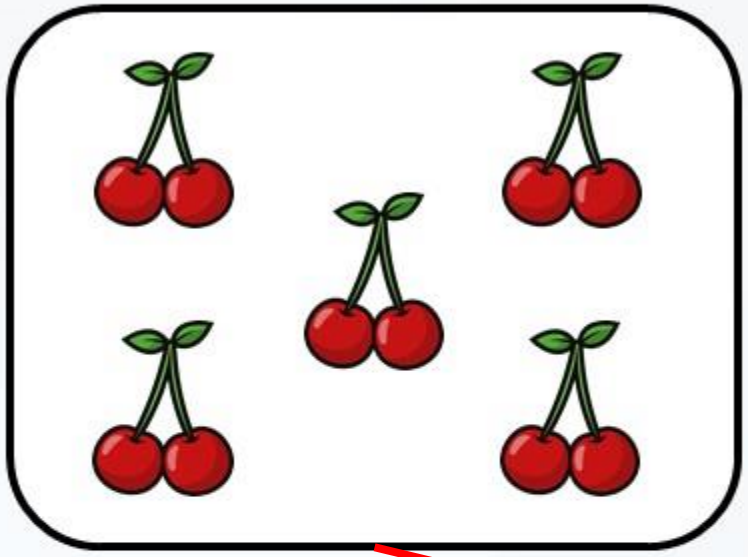

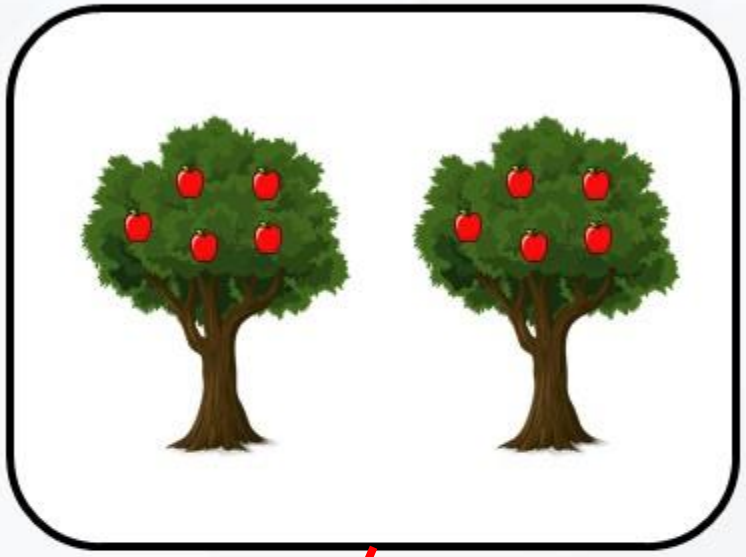

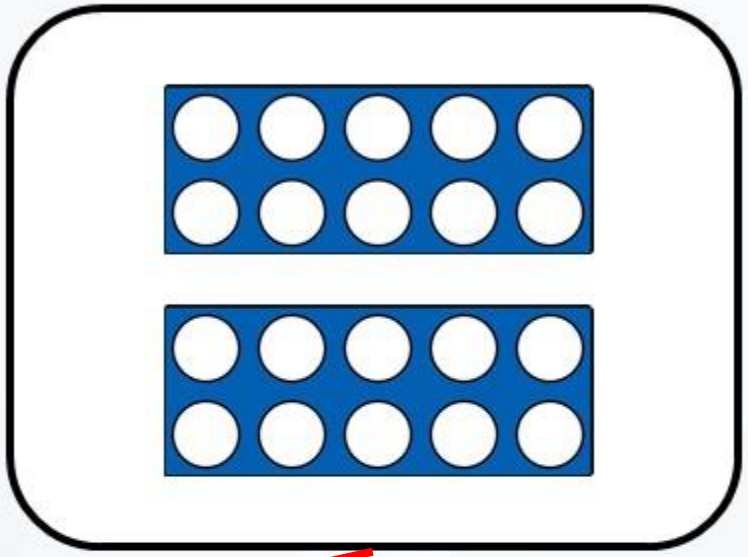

Fluency

Match each picture to the correct addition sum.

10 + 10

5 + 5

2 + 2 + 2 +2 + 2

© Primary Stars Education

Task – Write an addition sum for each picture.

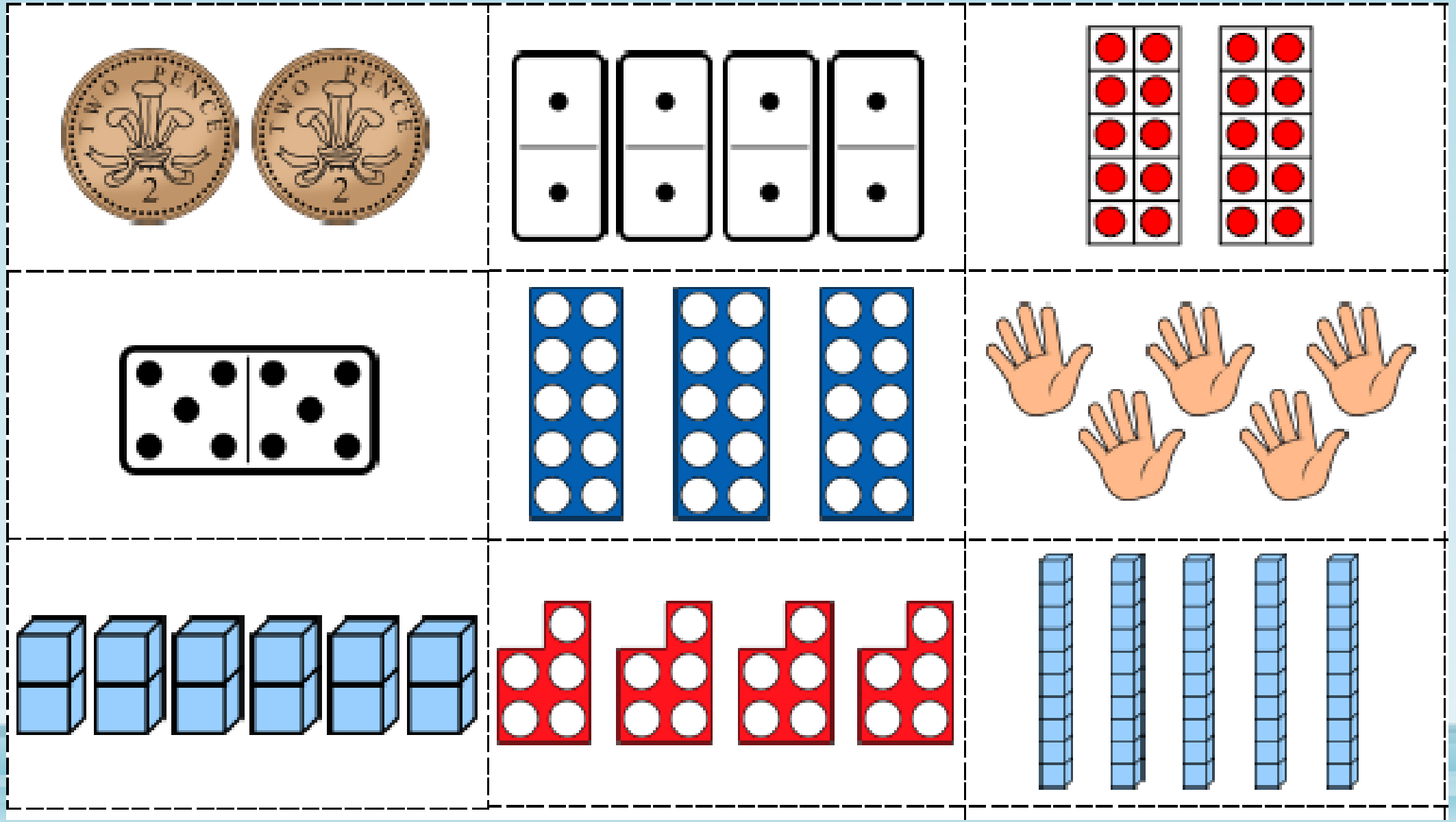